Homework No. 07 (Fall 2023)

PHYS 205A-002: UNIVERSITY PHYSICS

School of Physics and Applied Physics, Southern Illinois University–Carbondale

Due date: Monday, 2023 Oct 23, 2:00 PM, on D2L

Instructions

- You are encouraged to use any of the resources to complete this homework. However, the extent to which you depend on resources while doing homework is usually a measure of how much extra work you need to put in to master the associated concepts. Solutions should be the last resource.
- Describe your thought process in detail and organize it clearly. Make sure your answer has units and the right number of significant digits.
- After completion, scan the pages as a single PDF file, and submit the file on D2L (under Assessments → Assignments).

Problems

1. (**10 points.**) A mass of $m = 25.0\,\mathrm{kg}$ slides down a frictionless incline that makes an angle of $\theta = 30.0°$ with the horizontal. Assume that the mass starts from rest. The two forces acting on the mass during the slide are the normal force and the force of gravity. The mass slides $d = 10.0\,\mathrm{m}$ along the incline.

   (a) Determine the work done by the force of gravity.

   (b) Determine the work done by the normal force.

   (c) Determine the change in the gravitational potential energy of the mass.

   (d) Determine the change in the kinetic energy of the mass.

   [**Solution**, see 2023S MT-03 P01]

2.

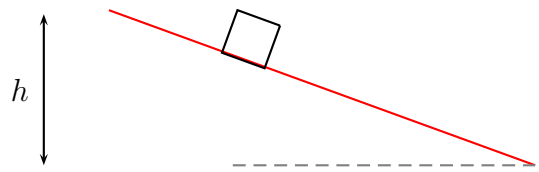

Figure 1: Problem 2.

(**10 points.**) A 25 kg mass slides down an inclined plane. see Figure 1, Determine the work done by the force of friction while while it falls a vertical height of $h = 10.0\,\mathrm{m}$ and gains a speed of $5.0\,\mathrm{m/s}$ starting from rest.

   [See 2021S MT-03 P02]

3.

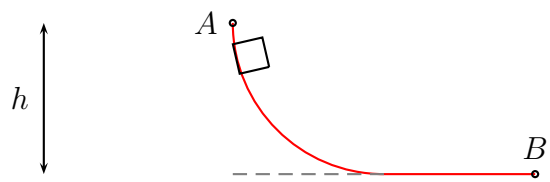

Figure 2: Problem 3.

(**10 points.**) A 25 kg mass slides down a frictionless surface, see Figure 2, from point A to point B starting from rest. Determine the speed at point B if it falls a vertical height of $h = 10.0\,\mathrm{m}$.

   [See 2023S MT-03 P05]

4.

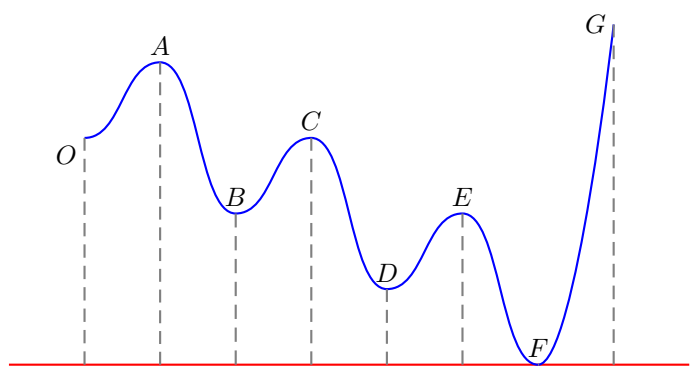

Figure 3: Problem 4

(**10 points.**) A roller coaster of mass $m = 500.0\,\mathrm{kg}$ moves on the curve described in Figure 3. Assume frictionless surface. It starts from rest, $v_A = 0\,\mathrm{m/s}$ at point A height at $h_A = 40.0\,\mathrm{m}$.

(a) What is the work done by the normal force?

(b) Determine the velocity of the mass at point E, given $h_E = 20.0\,\mathrm{m}$.

(c) How does your result depend on the mass.

[**Solution**, see 2022F MT-03 P05, 2017F MT-03 P04, 2015F MT-03 P03, 2014F MT-03 P01]

5.

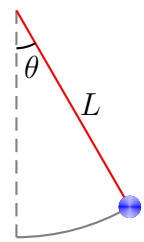

Figure 4: Problem 5.

(**10 points.**) Figure 4 shows a pendulum of length $L = 3.0\,\mathrm{m}$ and mass $m = 5.0\,\mathrm{kg}$. It starts from rest at angle $\theta = 30.0°$. Determine the velocity of the mass when $\theta = 0$.

[**Solution**, see 2017F MT-03 P02, 2016F MT-03 P03]

6.

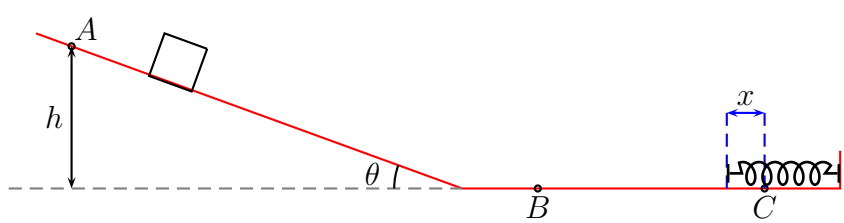

Figure 5: Problem 6.

(**10 points.**) A mass $m = 20.0\,\mathrm{kg}$ slides down a frictionless incline, starting from rest at point A at height $h = 1.0\,\mathrm{m}$. After sliding down the incline it moves horizontally on a frictionless surface before coming to rest by compressing a spring of spring constant $k = 2.0 \times 10^4\,\mathrm{N/m}$ by a length x. See Figure 5.

(a) Determine the velocity of the mass at point B.

(b) Determine the maximum compression x in the spring.

[**Solution**, see 2022F MT-03 P06, 2017F MT-03 P02, 2016F MT-03 P04, 2015F MT-03 P04]

7.

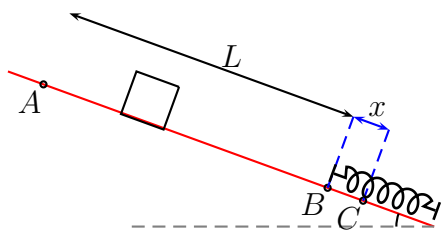

Figure 6: Problem 7.

(**10 points.**) A $3.0 \times 10^2\,\mathrm{kg}$ mass slides down a frictionless incline, starting from rest at point A. The incline makes an angle of 30° with respect to the horizontal. After sliding down a distance $L = 2.0\,\mathrm{m}$ (along the incline) it hits a spring of spring constant $4.0 \times 10^4\,\mathrm{N/m}$ at point B. The mass is brought to rest at point C when the spring is compressed by length x. See Figure 6. Determine the compression x.

[**Solution**, see 2014F MT-03 P02]